Name _____

Make Picture Graphs

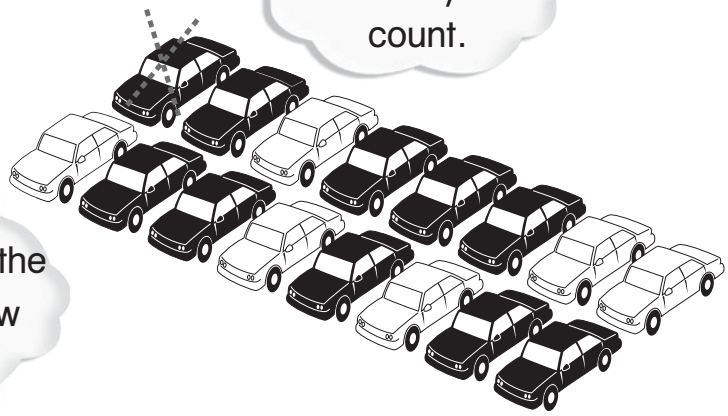

Are there more black cars or white cars?
Complete the picture graph to find out.

Cross out each car as you count.

Draw a ◯ in the graph to show each car.

Black and White Cars										
black	◯									
white										

Each ◯ stands for 1 car.

Use the picture graph to answer each question.

1. How many 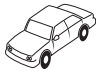 are there? _____ 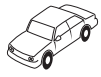

2. How many 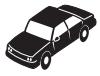 are there? _____ 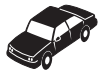

3. Are there more 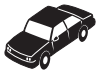 or 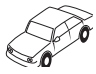 ? Circle. 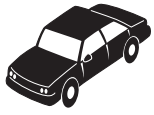 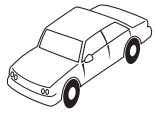

© Houghton Mifflin Harcourt Publishing Company

Name _____

Read Bar Graphs

A **bar graph** uses a bar to show how many.

This graph shows 6 children chose 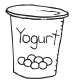 .

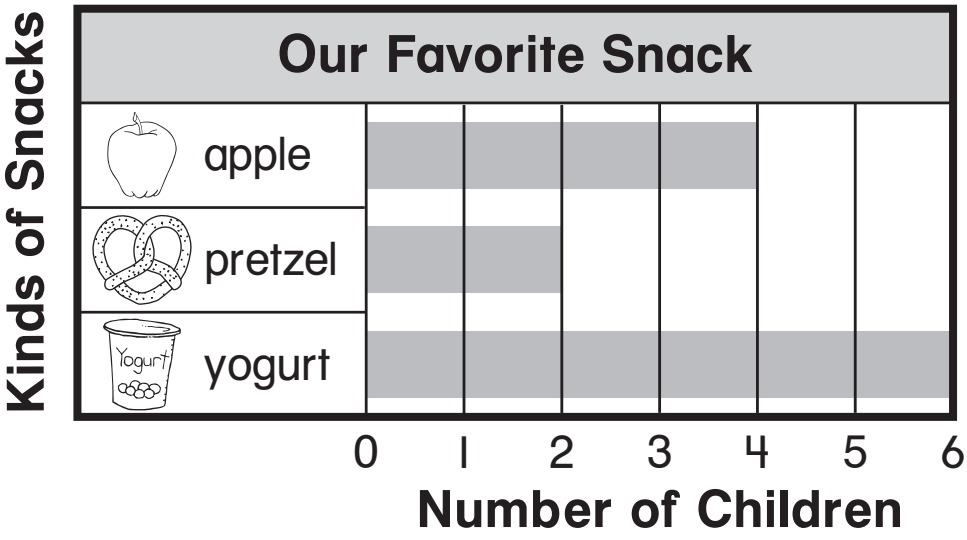

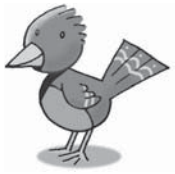

The longest bar shows the snack most children chose.

Use the bar graph to answer the question.

1. How many children chose 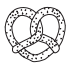 ? _____ children

2. How many children chose 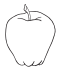 ? _____ children

3. Circle the snack the most children chose.

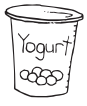 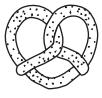 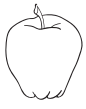

4. Circle the snack the fewest children chose.

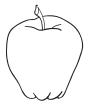 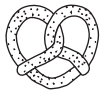 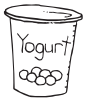

© Houghton Mifflin Harcourt Publishing Company